CHAPTER 28 EXERCISES

1.

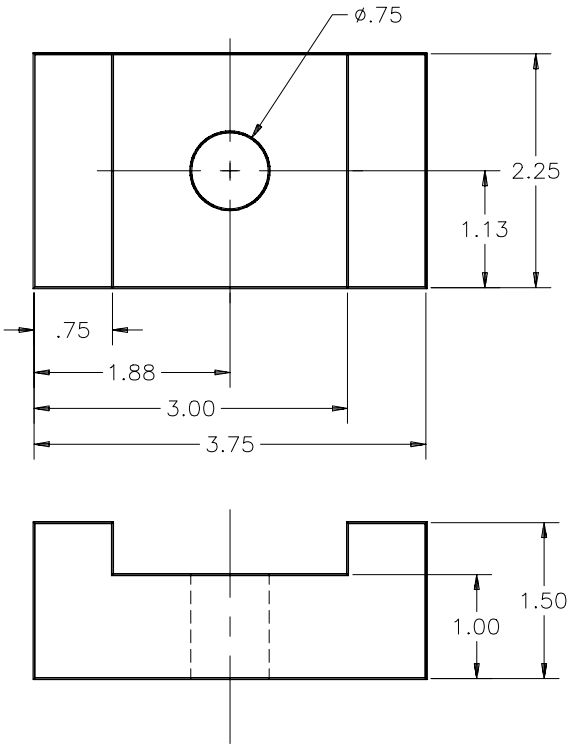

Figure ME28-1

Slide Block

Open the drawing of the slide block from CH25EX1-M. Complete the drawing as shown in Figure ME28-1 by adding the ***Diameter*** and the ***Linear*** dimensions. ***SaveAs*** **CH28EX1-M**.

2.

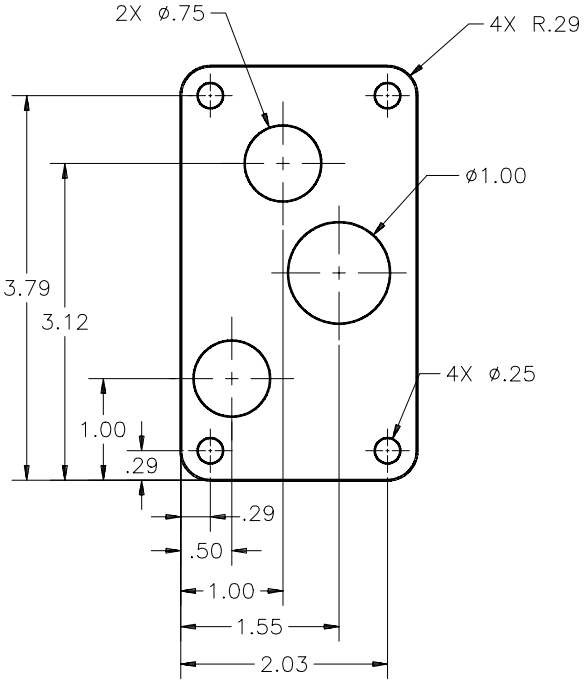

Figure ME28-2

Plate

Complete the drawing of the plate in Figure ME28-2. Create all location dimensions as ***Ordinate*** dimensions. ***Save*** the drawing as **CH28EX2-M**.

Copyright 2000 The McGraw-Hill Companies. All rights reserved.

3.

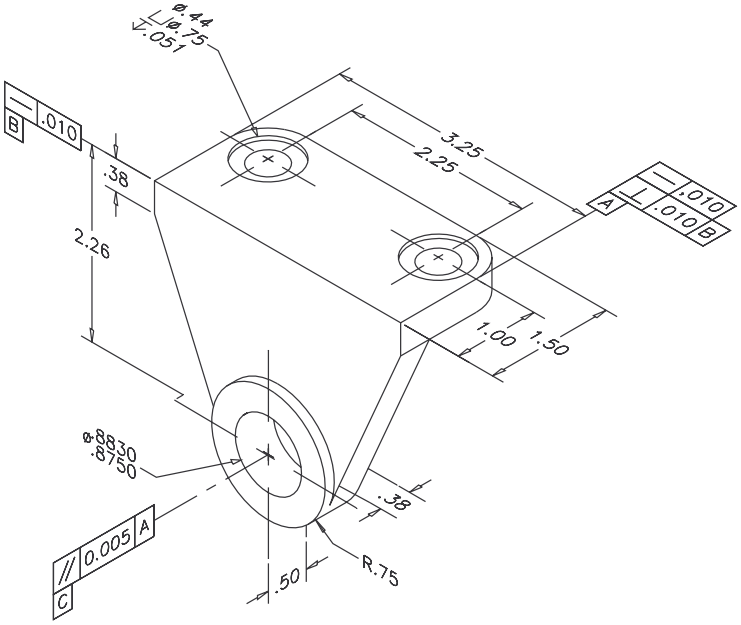

Figure ME28-3

Control Bracket

Draw all necessary views of Figure ME28-3. Place all dimensions and tolerance notations as shown. ***Save*** the drawing as **CH28EX3-M.**

4.

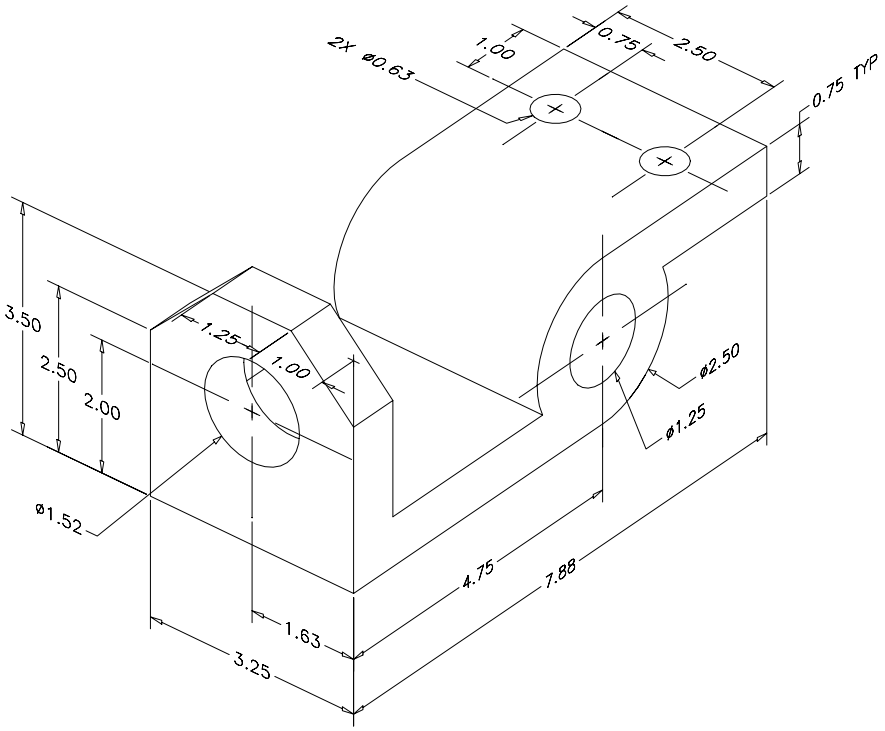

Figure ME28-4

Mounting Bracket

Complete a multiview drawing including the dimensions of the mounting bracket shown in Figure ME28-4. ***Save*** the drawing as **CH28EX4-M.**

Copyright 2000 The McGraw-Hill Companies. All rights reserved.